OCD011

UNIVERSITY OF BOLTON

OFF CAMPUS DIVISION

WESTERN INTERNATIONAL COLLEGE

BENG(HONS) MECHANICAL ENGINEERING

SEMESTER ONE EXAMINATION 2022/2023

MECHANICS OF MATERIALS AND MACHINES

MODULE NO: AME5012

Date: Saturday, 07 January 2023 **Time: 2:00 – 4:00**

INSTRUCTIONS TO CANDIDATES:

There are FIVE questions on this paper.

Answer any FOUR questions

All questions carry equal marks.

Marks for parts of questions are shown in brackets.

Electronic calculators may be used provided that data and program storage memory is cleaned prior to the examination.

CANDIDATES REQUIRE:

Formula Sheet (attached)
Graph Paper

PAST EXAMINATION

University of Bolton
Off Campus Division, Western International College
BEng (Hons) Mechanical Engineering
Semester 1 Examination 2022/2023
Mechanics Of Materials And Machines
Module No. AME5012

Q1

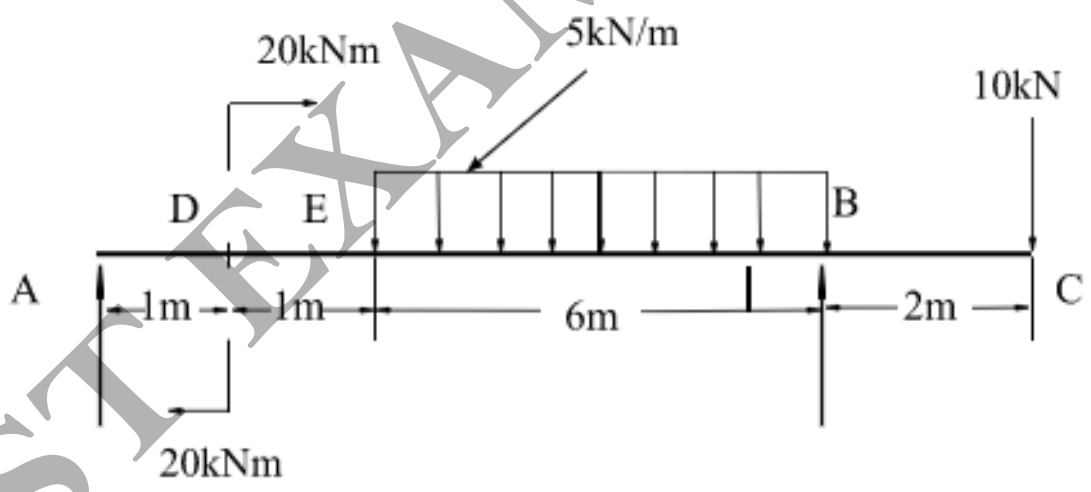

Figure Q1 simply supported overhanging beam

Total 25 marks

For the simply supported overhanging beam AC of length 10m which is supported at A and B, shown in **Figure Q1**, use Macaulay's method to determine:

a) the slope and deflection equations for the beam (16 marks)

b) the slope at A and B (6 marks)

c) the deflection at D (3 marks)

Take Flexural rigidity, EI = 20 x 10^6 N/m^2

Given Length; AD=1m; DE=1m; EB=6m; BC=2m

PLEASE TURN THE PAGE

PAST EXAMINATION

Q2.

A damped spring-mass system with mass m = 15kg, spring stiffness k = 40 kN/m and damping ratio ξ = 0.25 is subjected to a simple harmonic disturbing force of 70 cos 25t newtons. Determine:

a) the amplitude and phase lag of the steady state vibrations (12 marks)

b) the amplitude of the steady state vibration when $\omega = \omega_n$ (4 marks)

c) the frequency of the varying force, which will give maximum amplitude and the value of this maximum amplitude. (9 marks)

Total 25 marks

PLEASE TURN THE PAGE

PAST EXAMINATION

University of Bolton
Off Campus Division, Western International College
BEng (Hons) Mechanical Engineering
Semester 1 Examination 2022/2023
Mechanics Of Materials And Machines
Module No. AME5012

Q3

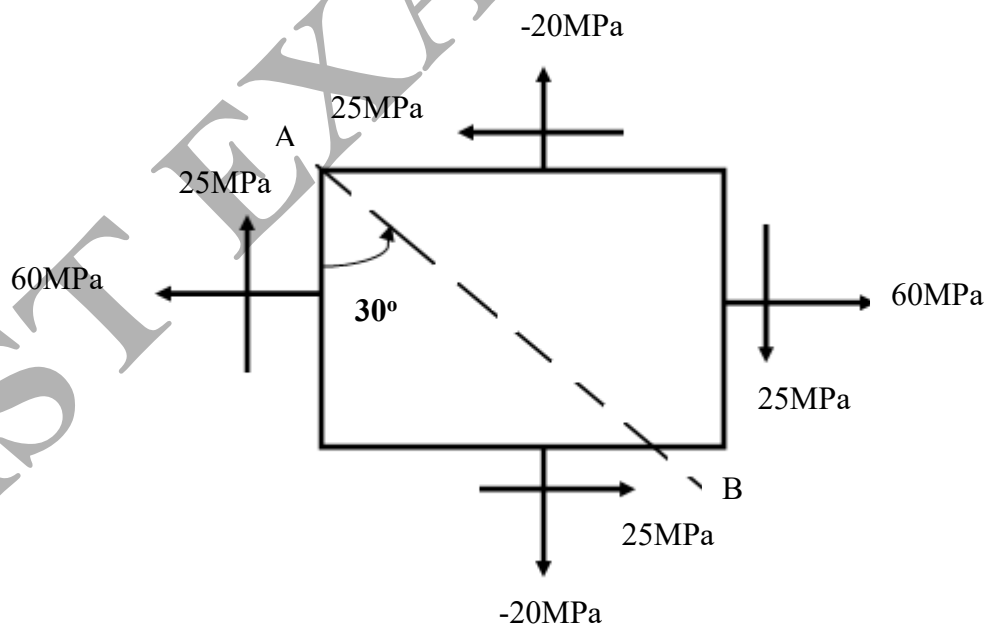

Figure Q3. Two dimensional stress system

Total 25 marks

An element of material is subjected to a two dimensional stress system as shown in **Figure Q3.**

a) Using a scale of 1 cm = 10 MPa, construct Mohr's stress circle (8 marks)

and hence determine :

(i) The magnitude of the principal stresses (3 marks)

(ii) The magnitude of the maximum shear stress (3 marks)

(iii) The normal and shear stresses on the plane AB (3 marks)

b) Confirm the magnitude of the principal stresses by calculation. (8 marks)

PLEASE TURN THE PAGE

PAST EXAMINATION

Q4

A thick-walled cylinder is subjected to an internal pressure of 70 MPa. If the cylinder internal diameter is 12 cm and external diameter is 18 cm, determine the following:

a) the circumferential (hoop) stress at the inside and outside radii

(8 marks)

b) the longitudinal stress across the wall section

(3 marks)

c) the change in the internal diameter and the change in length due to the internal pressure if the original length is 6m.

(6 marks)

d) Sketch the distribution of the circumferential and radial stresses across the wall section also indicating the longitudinal stress.

(8 marks)

Take Modulus of elasticity, E = 200GPa & Poisson's ratio, $\nu = 0.25$

Total 25 marks

PAST EXAMINATION

Q5

Figure Q5 shows a 45^0 rectangular strain gauge rosette which is bonded to the surface of a steel structural member.

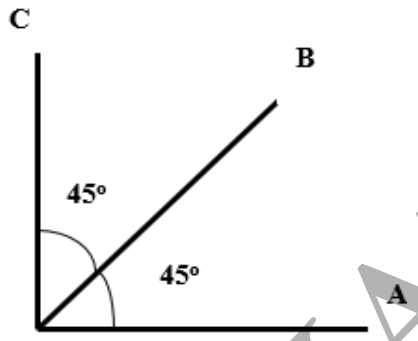

Figure Q5 45^0 rectangular strain gauge rosette

When the structure is loaded the strain readings are:

Gauge A: -434×10^{-6}

Gauge B: -144×10^{-6}

Gauge C: 538×10^{-6}

a) Construct and label Mohr's strain circle to a scale of 1cm = 100×10^{-6} (10 marks)

b) Superimpose Mohr's stress circle onto the strain circle. (5 marks)

c) From the two circles, determine :

(i) The principal strains (2 marks)

(ii) The principal stresses (4 marks)

d) Verify the magnitudes of the principal stresses using the appropriate formula. (4 marks)

Take Modulus of elasticity, E = 200 GPa, Poisson's ratio $\nu = 0.3$

Total 25 marks

END OF QUESTIONS
PLEASE TURN THE PAGE FOR FORMULA SHEET

PAST EXAMINATION

University of Bolton
Off Campus Division, Western International College
BEng (Hons) Mechanical Engineering
Semester 1 Examination 2022/2023
Mechanics Of Materials And Machines
Module No. AME5012

FORMULA SHEET

Deflection

$$EI\frac{d^2y}{dx^2} = M$$

Complex Stress

$$\sigma_\theta = \frac{\sigma_x + \sigma_y}{2} + \left(\frac{\sigma_x - \sigma_y}{2}\right) \cos 2\theta - \tau \sin 2\theta$$

$$\tau_\theta = \left(\frac{\sigma_x - \sigma_y}{2}\right) \sin 2\theta + \tau \cos 2\theta$$

$$\tan 2\theta_p = \frac{-2\tau}{\sigma_x - \sigma_y}$$

Complex Strain

$$\text{Radius of stress circle} = \frac{(1-\nu)}{(1+\nu)} \text{ x Radius of strain circle}$$

$$\text{Stress circle} = \frac{E}{(1-\nu)} \text{ x strain scale}$$

$$\sigma_1 = \frac{E(\varepsilon_1 + \nu\varepsilon_2)}{1-\nu^2} \qquad \sigma_2 = \frac{E(\varepsilon_2 + \nu\varepsilon_1)}{1-\nu^2}$$

Thick Cylinder

Lame′ Equations

$$\sigma_c = A + \frac{B}{r^2},\ \sigma_R = A - \frac{B}{r^2}$$

Strain Format

$$\varepsilon_x = +\frac{\sigma_x}{E} - \nu\frac{\sigma_y}{E} - \nu\frac{\sigma_z}{E}$$

PAST EXAMINATION

PLEASE TURN THE PAGE

Strain along any angle

$$\varepsilon_\theta = \varepsilon_x sin2\theta + \varepsilon_y cos2\theta + \gamma_{xy} sin\,\theta cos\,\theta$$

Vibrations

$$f_n = \frac{\varpi_n}{2\pi} \qquad \omega_n = \sqrt{\frac{k}{m}}$$

Damped $\quad f_d = \frac{\omega_d}{2\pi} \qquad \omega_d = \omega_n\sqrt{1-\xi^2}$

Log Decrement $\quad \ell_n \frac{x_1}{x_r} = \frac{2\pi(r-1)\xi}{\sqrt{1-\xi^2}}$

Critical Damping $\quad C_c = 2m\,\omega_n \qquad \xi = \frac{C}{C_c}$

Forced $\quad X_0 = \frac{F/K}{\sqrt{(2\xi r)^2 + (1-r^2)^2}} \qquad \phi = \tan^{-1}\frac{2\xi r}{1-r^2}, \quad r = \frac{\omega}{\omega_n}$

$$r_{res} = \sqrt{1-2\xi^2}, \quad r_{res} = \frac{\omega_{res}}{\omega_n}$$

Transmissibility $\quad F_T = \sqrt{(kX_0)^2 + (c\omega X_0)^2}$

END OF FORMULA SHEET

END OF PAPER

PAST EXAMINATION